Vedantu
LIVE ONLINE TUTORING

Study Material

Downloaded from Vedantu

FREE LIVE ONLINE
MASTER CLASSES
FREE Webinars by Expert Teachers

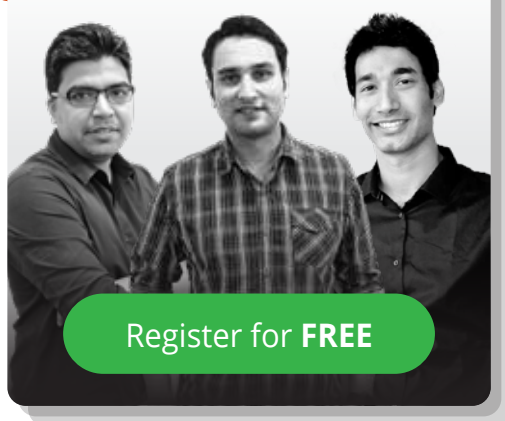

Register for FREE

About Vedantu

Vedantu is India's largest **LIVE online teaching platform** with best teachers from across the country.

Vedantu offers Live Interactive Classes for **JEE, NEET,** KVPY, NTSE, Olympiads, **CBSE, ICSE,** IGCSE, IB & State Boards for Students Studying in **6-12th Grades** and Droppers.

Awesome Master Teachers

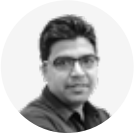

Anand Prakash
B.Tech, IIT Roorkee
Co-Founder, Vedantu

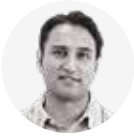

Pulkit Jain
B.Tech, IIT Roorkee
Co-Founder, Vedantu

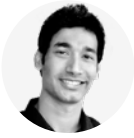

Vamsi Krishna
B.Tech, IIT Bombay
Co-Founder, Vedantu

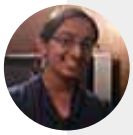

My mentor is approachable and **guides me in my future aspirations as well**.

Student - **Ayushi**

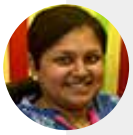

My son loves the sessions and **I can already see the change.**

Parent - **Sreelatha**

10,04,600+ Hours of LIVE Learning

9,49,900+ Happy Students

95% Top Results

95% Students of Regular Tuitions on Vedantu scored above **90%** in exams!

Vedantu

FREE MASTER CLASS SERIES

- For **Grades 6-12th** targeting **JEE, CBSE,** ICSE & much more
- **Free 60 Minutes Live Interactive** classes everyday
- Learn from the **Master Teachers** - India's best

Register for **FREE**

Limited Seats!

Vedantu

Download
Vedantu's App & Get

- All Study Material with Solution
- LIVE Doubt Solving
- Daily LIVE Classes
- FREE Tests and Reports

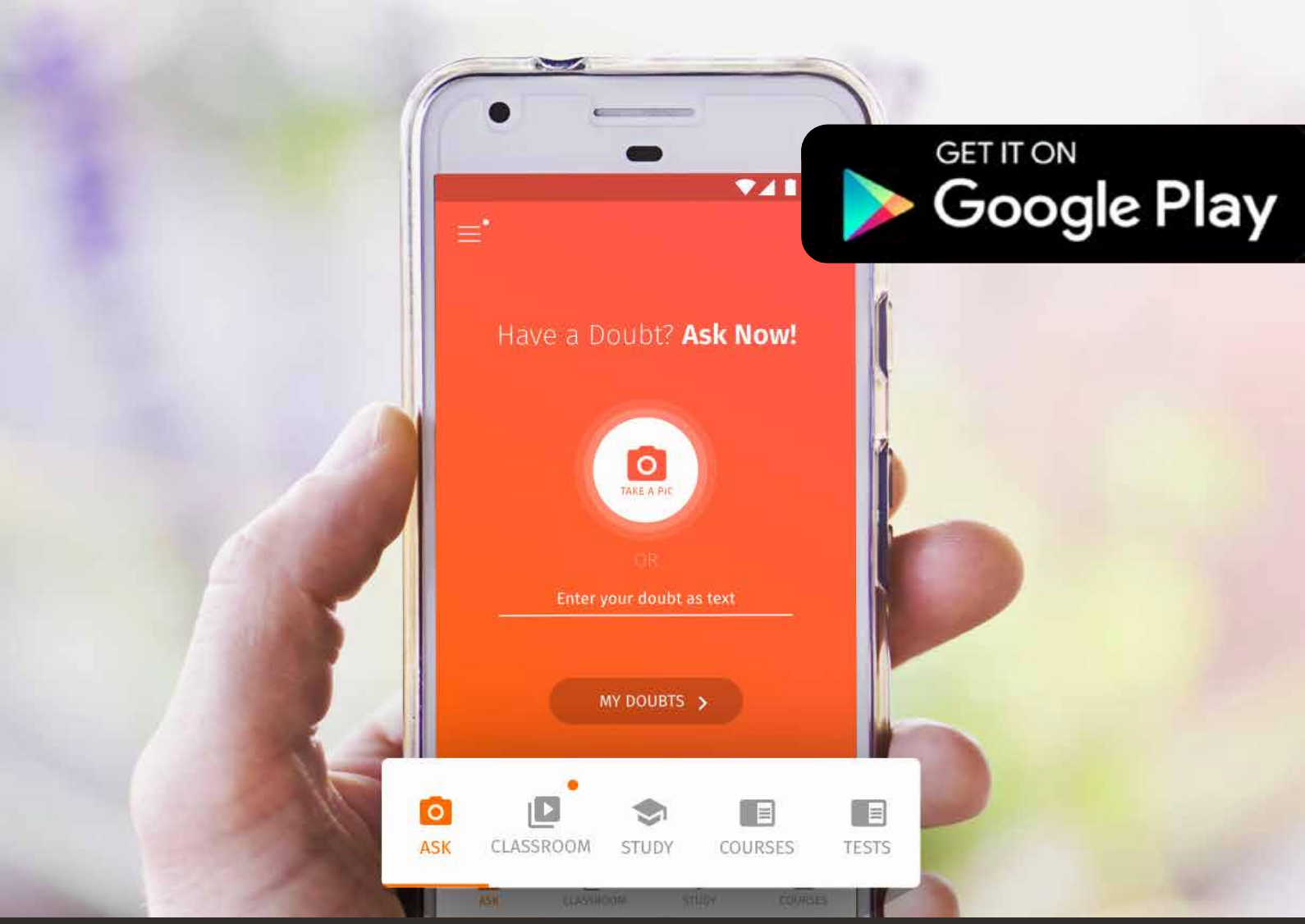

DOWNLOAD THE APP

Circles

Tangent to a Circle

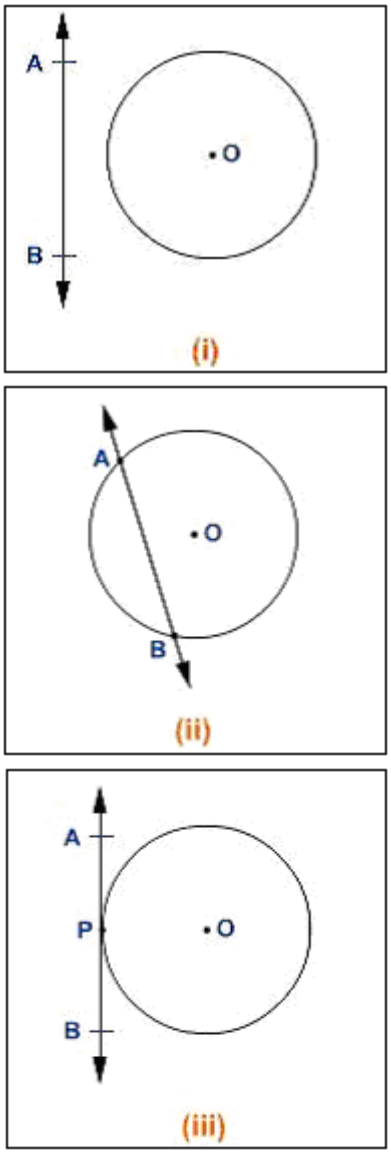

A tangent is a line touching a circle at one point

1. **Non-intersecting line** - fig (i): The circle and the line AB have no common point.
2. **Secant** - fig (ii): The line AB intersects the circle at two points A and B. AB is the secant of the circle.
3. **Tangent** - fig (iii): The line AB touches the circle at only one point. P is the point on the line and on the circle. P is called the point of contact. AB is the tangent to the circle at P.

Study Materials

NCERT Solutions for Class 6 to 12 (Math & Science)
Revision Notes for Class 6 to 12 (Math & Science)
RD Sharma Solutions for Class 6 to 12 Mathematics
RS Aggarwal Solutions for Class 6, 7 & 10 Mathematics
Important Questions for Class 6 to 12 (Math & Science)
CBSE Sample Papers for Class 9, 10 & 12 (Math & Science)
Important Formula for Class 6 to 12 Math
CBSE Syllabus for Class 6 to 12
Lakhmir Singh Solutions for Class 9 & 10
Previous Year Question Paper
CBSE Class 12 Previous Year Question Paper
CBSE Class 10 Previous Year Question Paper
JEE Main & Advanced Question Paper
NEET Previous Year Question Paper

Vedantu Innovations Pvt. Ltd.
Score high with a personal teacher, Learn LIVE Online!
www.vedantu.com

Number of Tangents from a Point on a Circle

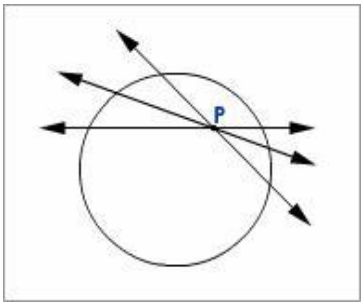

From a point inside a circle, no tangents can be drawn to the circle.

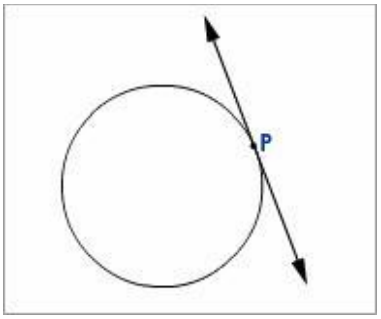

From a point on a circle, only 1 tangent can be drawn to the circle.

In this figure, P is a point on the circle. There is only 1 tangent at P. P is called the point of contact.

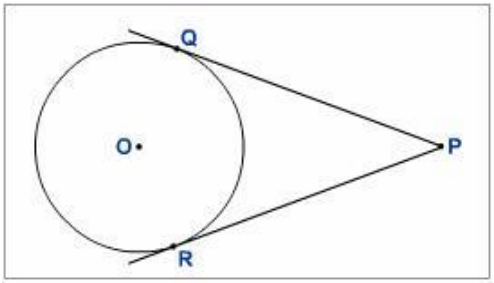

From a point outside a circle, exactly 2 tangents can be drawn to the circle. In this figure, P is the external point. PQ and PR are the tangents to the circle at points Q and R respectively. The length of a tangent is the length of the segment of the tangent from the external point to the point of contact. In this figure, PQ and PR are the lengths of the 2 tangents.

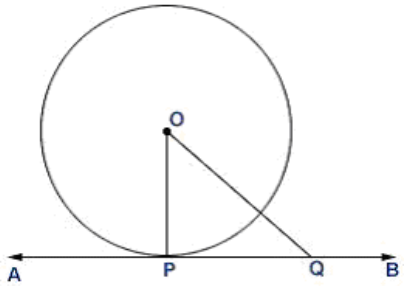

Theorem 1:

The tangent at any point of a circle is perpendicular to the radius through the point of contact.

Given:
AB is a tangent to the circle with centre O. P is the point of contact. OP is the radius of the circle.
To prove:
OP $\perp$ AB
Proof:
Let Q be any point (other than P) on the tangent AB.
Then Q lies outside the circle.
$\Rightarrow OQ > r$
$\Rightarrow OQ > OP$ For any point Q on the tangent other than P.
$\Rightarrow$ OP is the shortest distance between the point O and the line AB.
$\Rightarrow$ OP $\perp$ AB
($\because$ The shortest line segment drawn from a point to a given line, is perpendicular to the line)
Thus, the theorem is proved.
From the above theorem,
1. The perpendicular drawn from the centre to the tangent of a circle passes through the point of contact.
2. If OP is a radius of a circle with centre O, a perpendicular drawn on OP at P, is the tangent to the circle at P.

Theorem2:
The lengths of tangents drawn from an external point to a circle are equal.

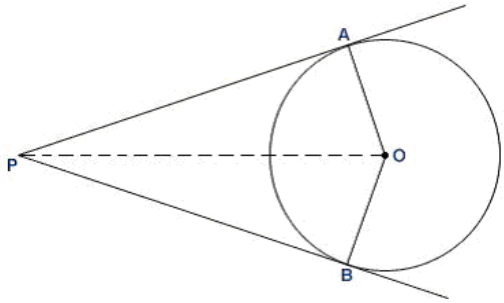

Given:
P is an external point to a circle with centre O. PA and PB are the tangents from P to the circle. A and B are the points of contact.
To prove:
PA = PB
Construction:
Join OA, OB, OP.
Proof:
In triangle APO and BPO,

Statement	Reason
OA = OB	Radii of the same circle
$\angle OAP = \angle OBP = 90°$	The radius is perpendicular to the tangent at the point of the contact.
OP = OP	Common
$\Delta OAP \cong \Delta OBP$	By SAS postulate
PA = PB	CPCT(Third side of the triangles)

From the above theorem,

1. $\angle AOP = \angle BOP$ (CPCT) This states that the two tangents subtend equal angles at the centre of the circle
2. $\angle APO = \angle BPO$ (CPCT) The tangents are equally inclined to the line joining the point and the centre of the circle.
   Or the centre of the circle lies on the angle bisector of the $\angle APB$.

Vedantu
LIVE ONLINE TUTORING

Thank You
for downloading the PDF

FREE LIVE ONLINE

MASTER CLASSES
FREE Webinars by Expert Teachers

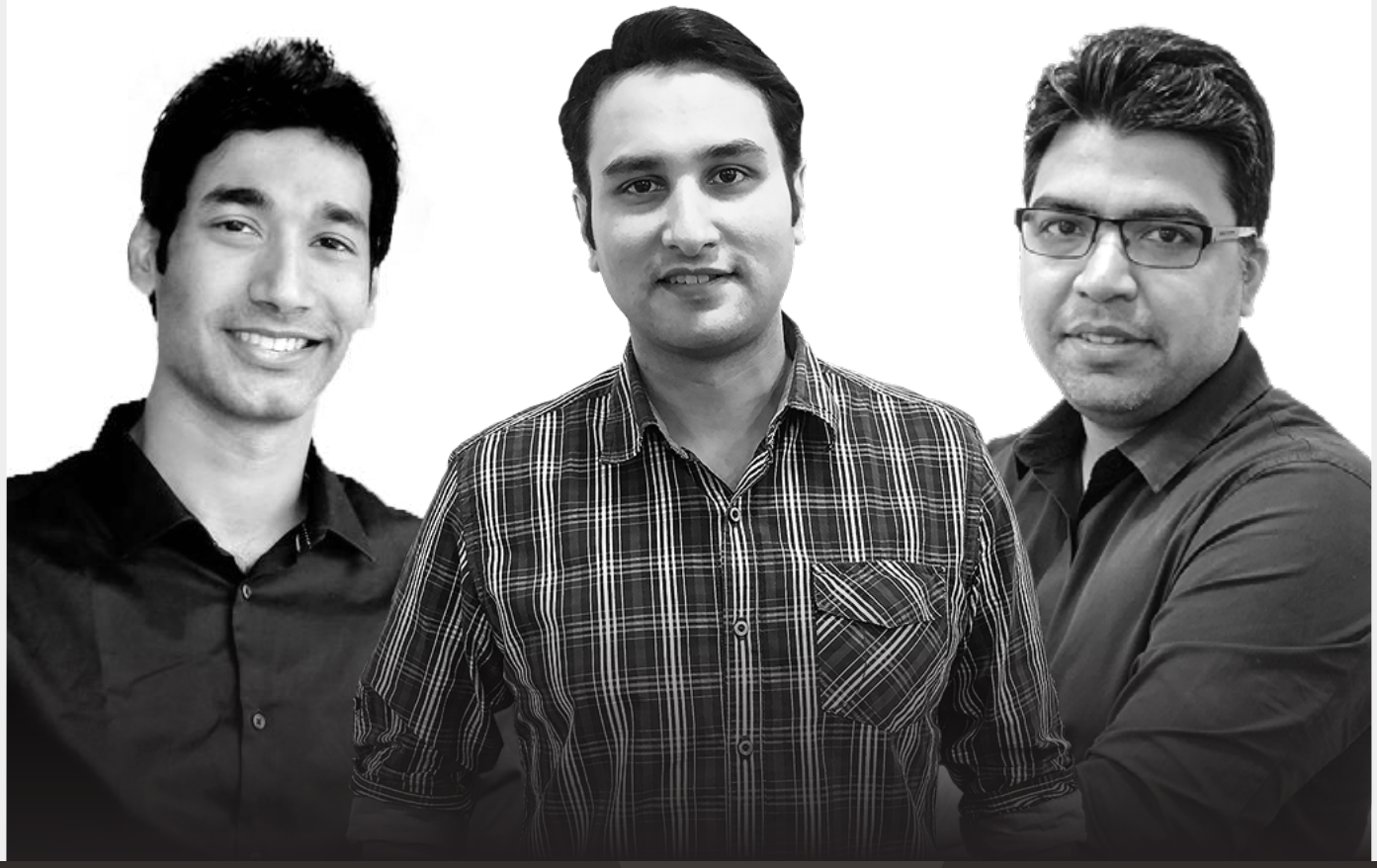

Vedantu
FREE MASTER CLASS SERIES

- For **Grades 6-12th** targeting **JEE, CBSE,** ICSE & much more
- **Free 60 Minutes Live Interactive** classes everyday
- Learn from the **Master Teachers** - India's best

Register for **FREE**

Limited Seats!