Thiruvananthapuram Educational District

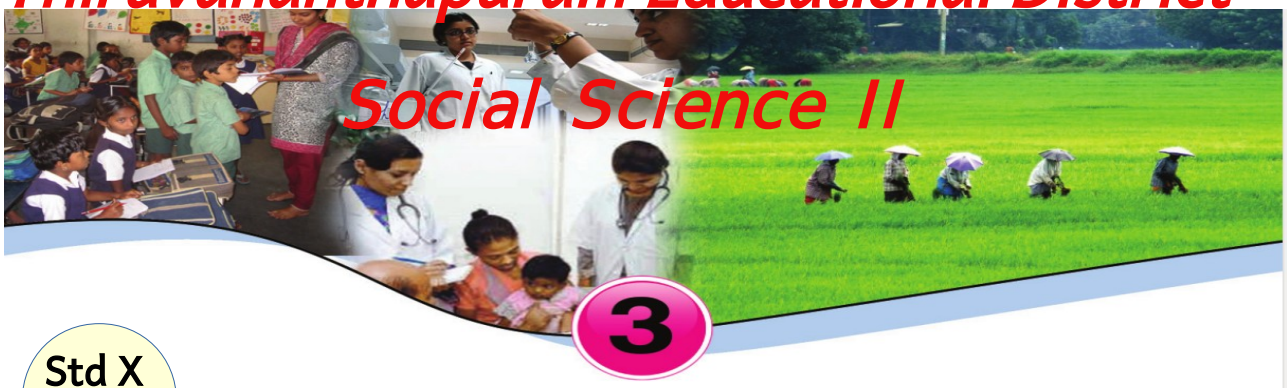

Std X
WS 4

Human Resource Development in India

***1.**

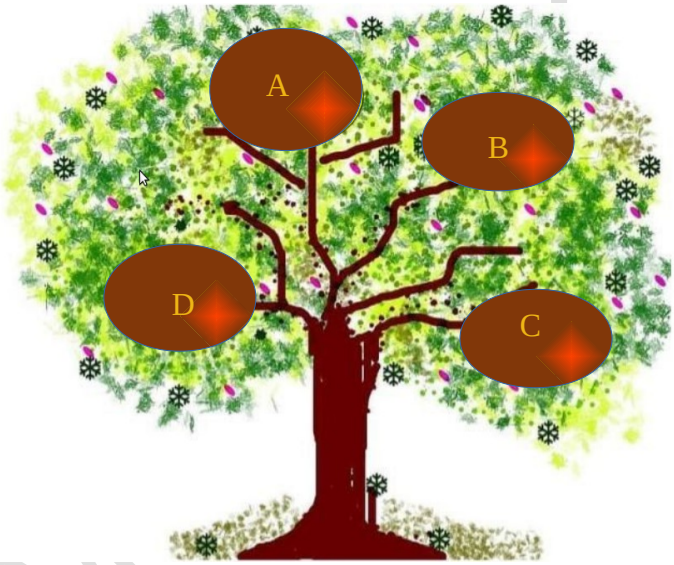

Complete the picture -levels of human resource development*

A- self effort of individual

B-

C-

D-

2.

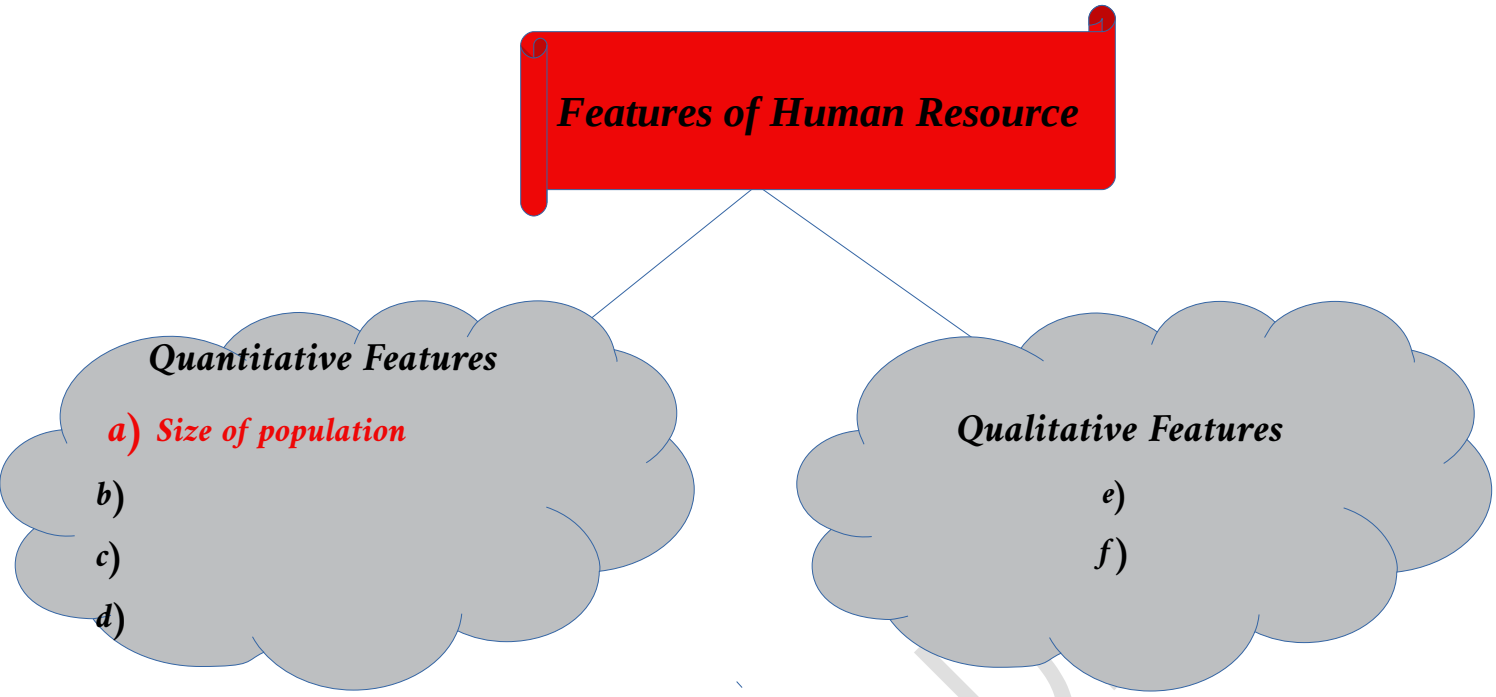

Fill Accordingly

- **Population density**
- **Health care**
- **Structure of population**
- **Growth of population**
- **Education**
- ***Size of population***

TVPM EDNL D

*3.

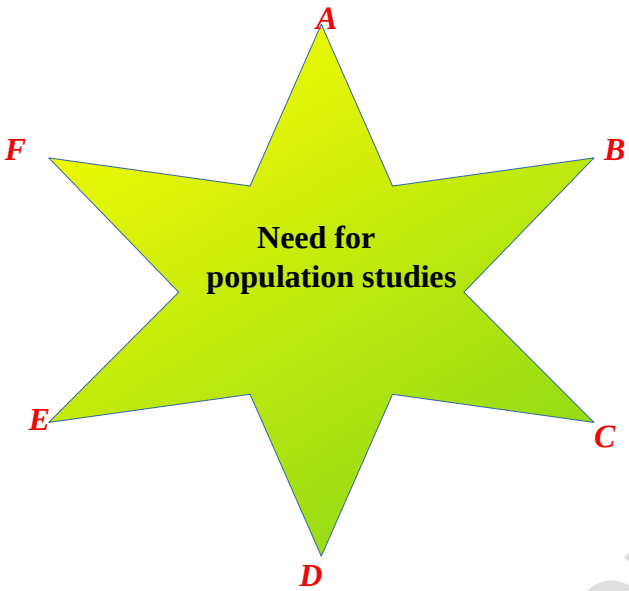

List out the need for population studies*

A- access the availability of human resources
B-
C-
D-
E-
F-

4. Match the following

A	B
1. Number of people per square KM area	a. size of population
2.Increase in the number of people in an area within a period of time	b. population growth rate
3.Increase in population in a year as compared to the previous year	c. population growth
4. Total number of people residing in a country at a particular time.	d. density of population

TVPM EDNL DIST

5. Examine the effect of birth rate, death rate and migration on the population

Birth rate increases Death rate decreases	***Populatin increases***
Birth rate decreases Death rate increases	
Birth rate and Death rate are equal	
Migration	***Population increases in one region but decreases in another region***

TVPM EDNL DIST

6. Complete the chart- problems in the health sector and education sector.

- *Problems of garbage*
- *Malnutrition*
- *Continuing dropout*
- *Lifestyle diseases*
- *Lack of quality*
- *Lack of basic facilities*

Health	Education
A. Problems of garbage	B ----------
C ----------	F ----------
E ----------	D. Lack of quality

7.

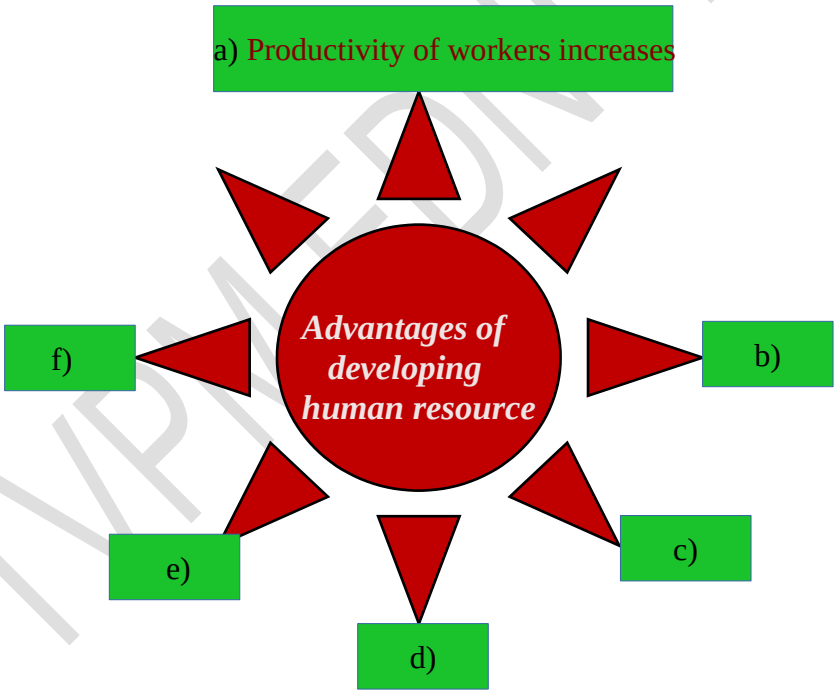

Complete the diagram

TVPM EDN DIST

8.

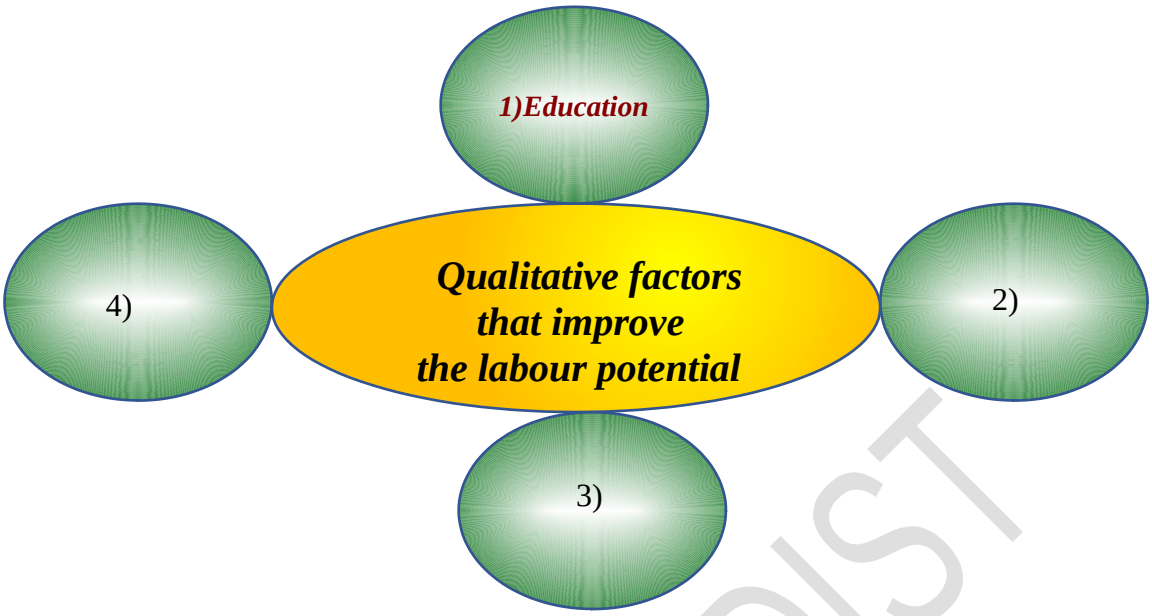

Complete the diagram

Prepared by Team Social , Thiruvanathapuram Educational District

TVPM EDNL DIST