10

SAMAGRA SHIKSHA KERALA

3 CHEMICAL MESSAGES FOR HOMEOSTASIS

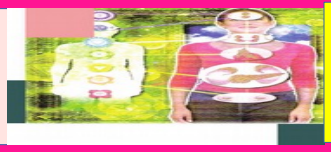

CLASS:18
26/08/201

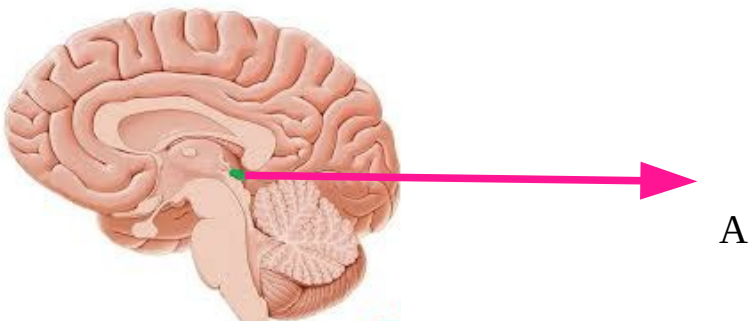

1 Analyse the figure shown below and answer the following questions.

A Identify the part labelled as A and where it is found?
B Write down its function.

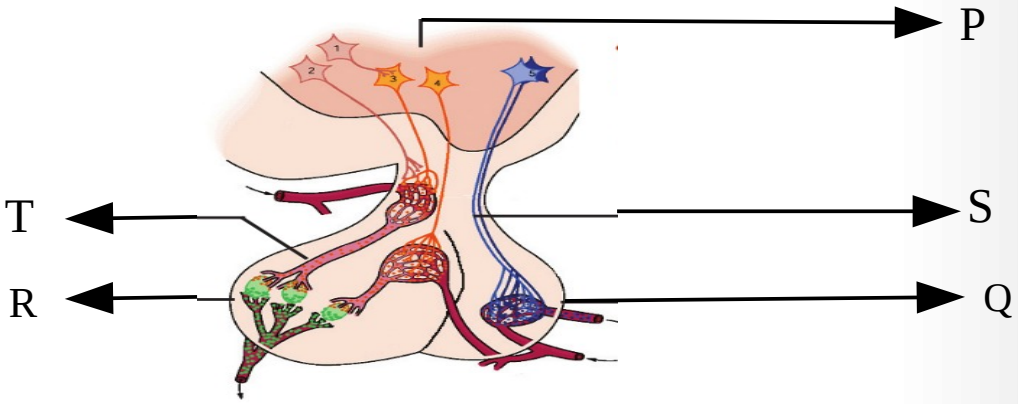

2 Observe the picture given below and answer the following questions.

A Name the part labelled as P, Q, R, S, T and where it is found?
B Name the hormones produced by the part labelled as P & R.
C How do the part labelled as P is connected to Q & R.

3 Complete the concept map given below:

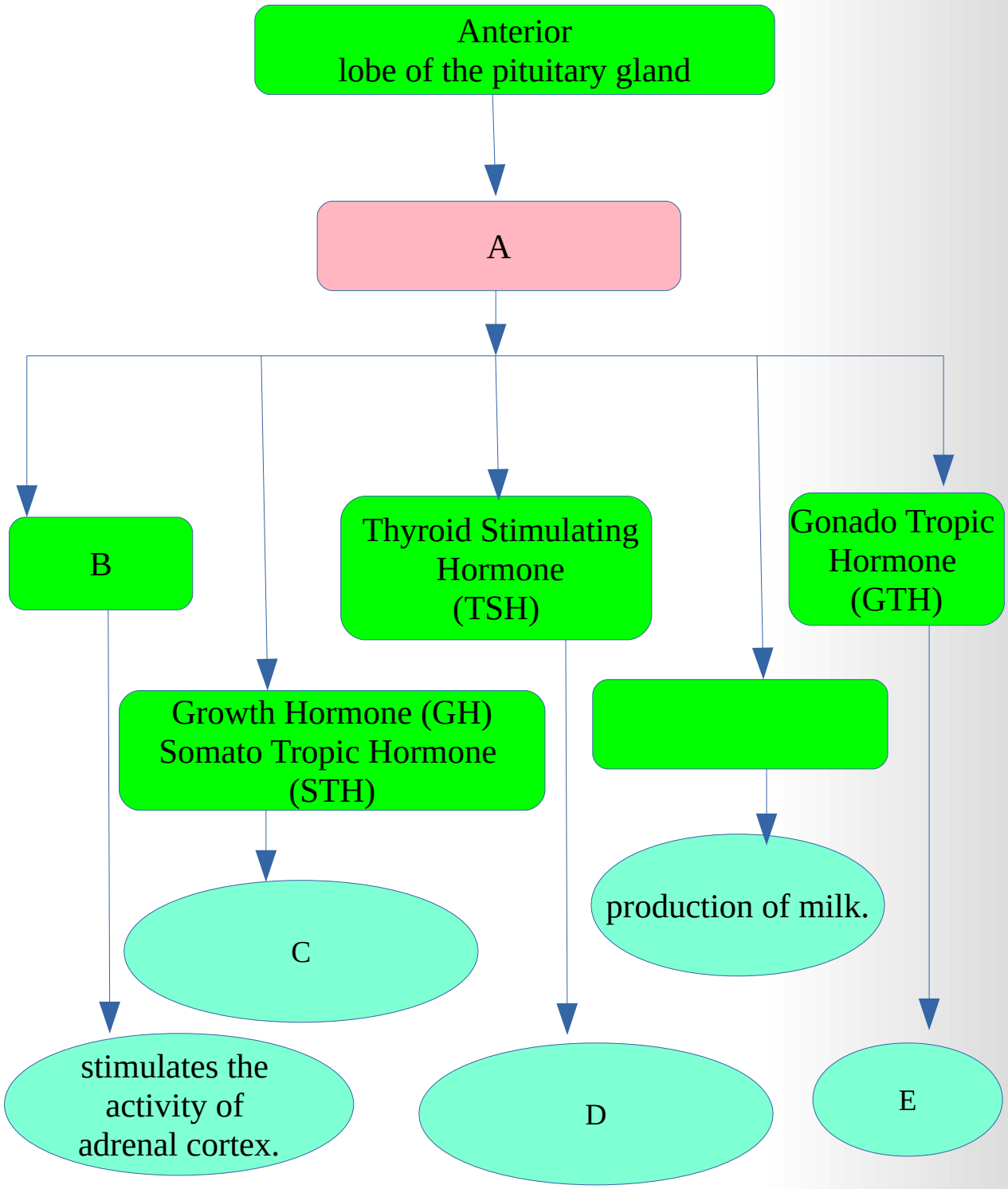

4 Observe the picture shown below and answer the questions.

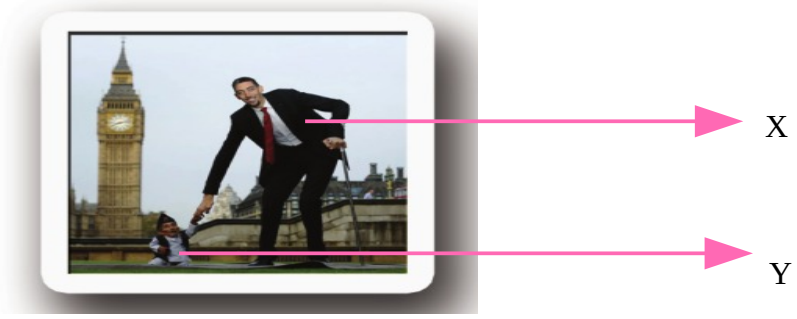

a Name the conditions of persons labelled as X and Y.

b Write down the reasons and symptoms associated with their condition.

5 Analyse the statements given below and write down its reasons?

A Pineal gland is called as “Biological Clock”.

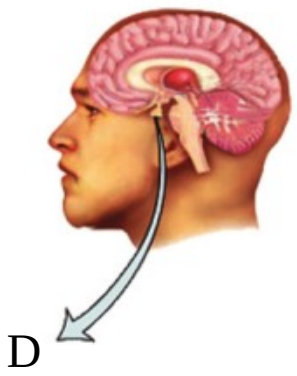

6 Analyse the figure shown below and answers the following questions.

A Identify the part labelled as D and where it is found?

B What is its significance?

7 Analyse the cartoon given below and answer the following questions.

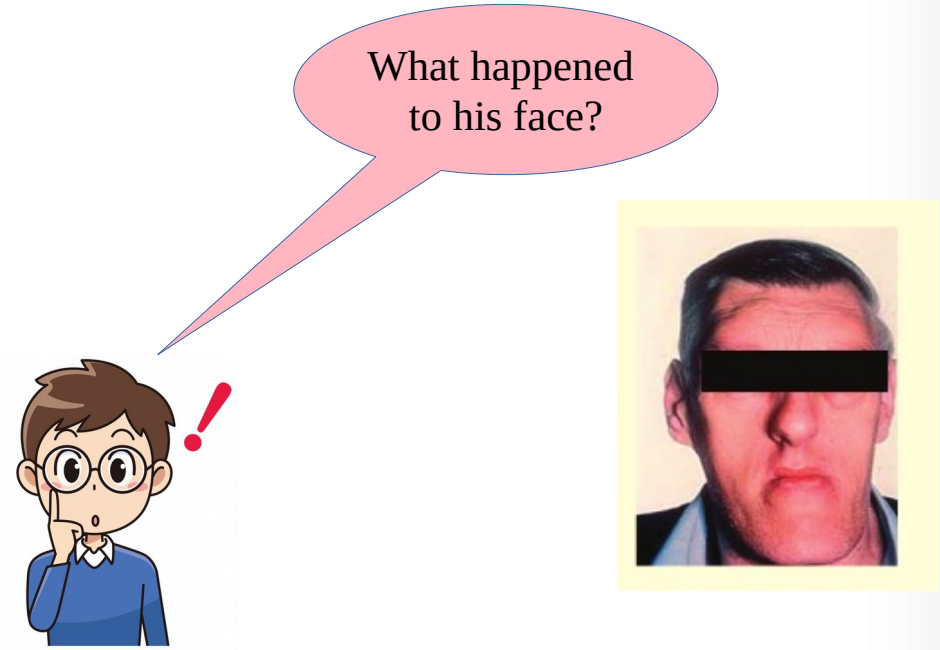

a Write down the name, causes and symptoms of his health problem.

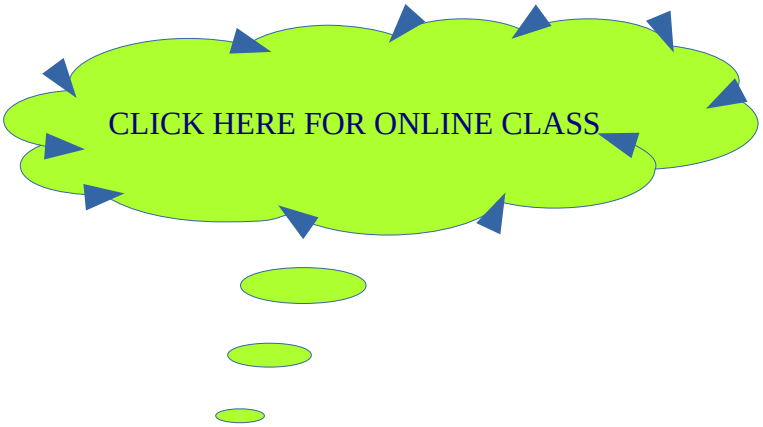