STD:4

MATHS

2. Wheel of Time-worksheet

Write the time each clock shows:

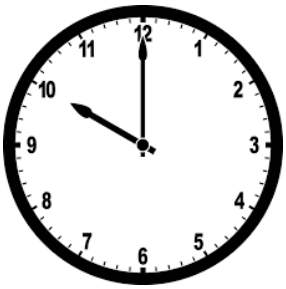

.....o’clock

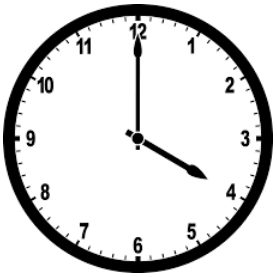

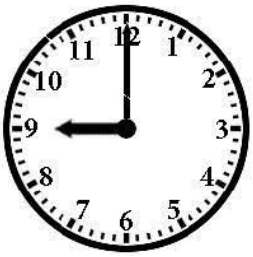

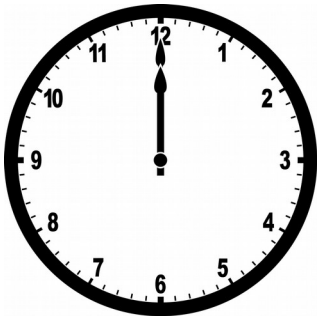

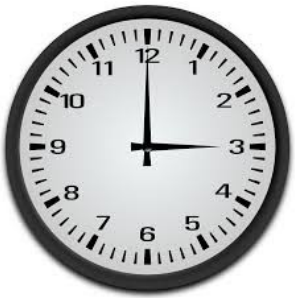

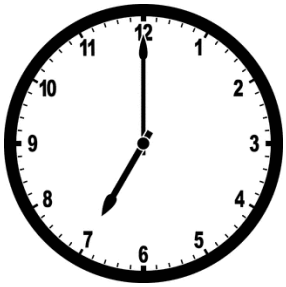

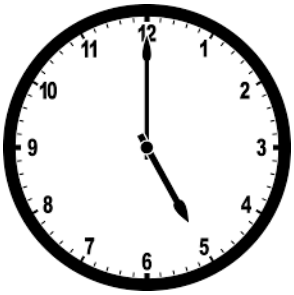

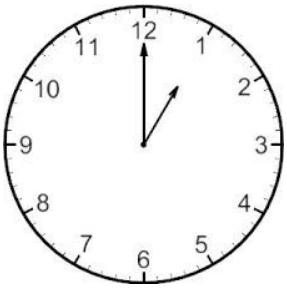

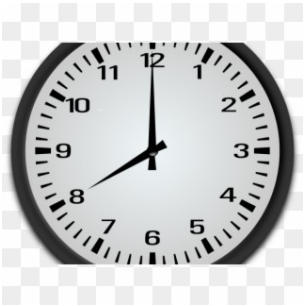

Is it difficult to tell minutes?

Remember multiplication table of 5.

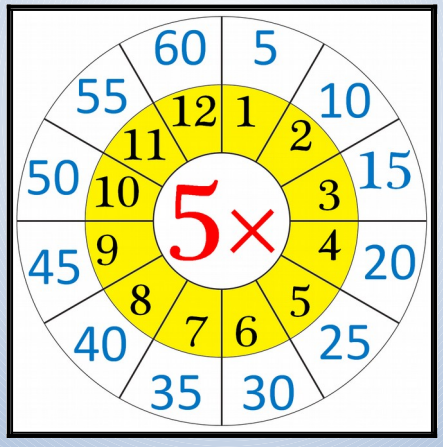

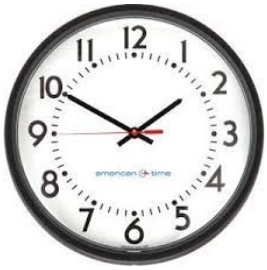

.....hour .....minutes

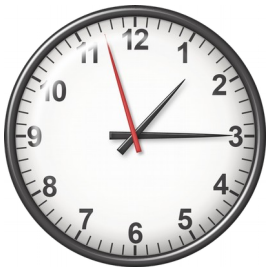

.....hour ....minutes

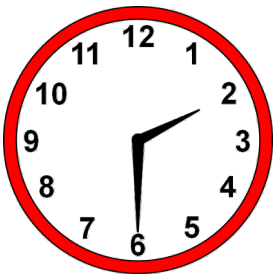

.....hour .....minutes

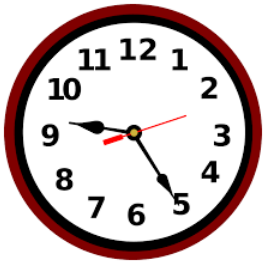

.....hour .....minutes

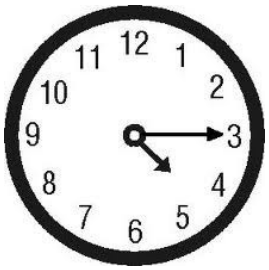

.....hour .....minutes

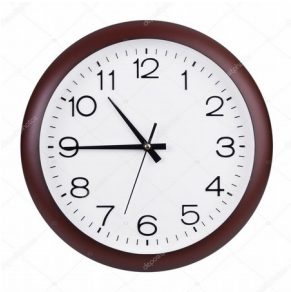

.....hour .....minutes

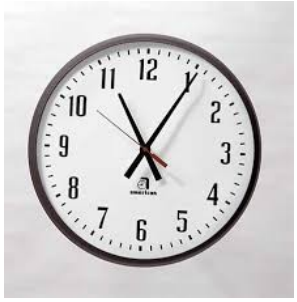

.....hour .....minutes

Draw hands in each clock to show the time below:

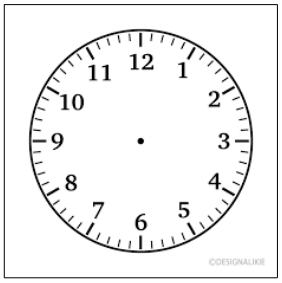

1 hour

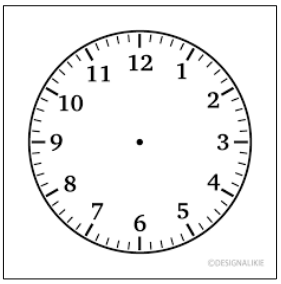

12 hour 15 minutes

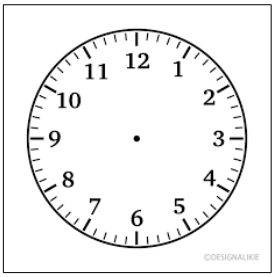

2 hour 25 minutes

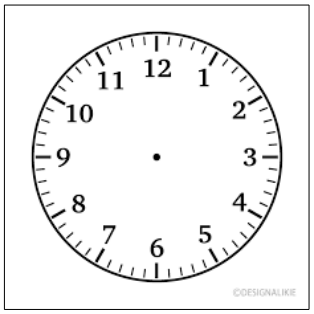

7 Hour 50 minutes

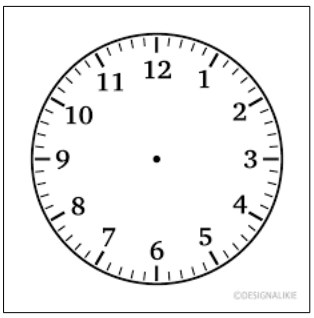

4 hour 35 minutes

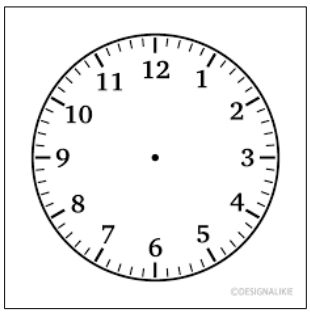

8 hour 43 minutes

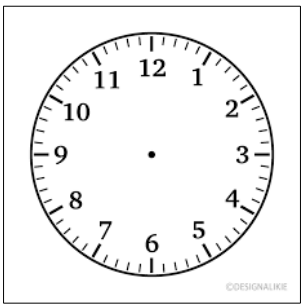

11 hour 20 minutes

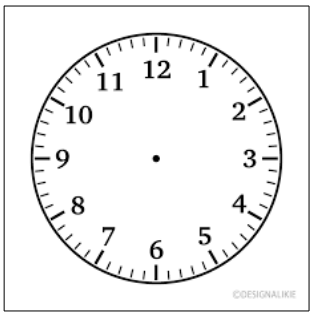

5 hour 55 minutes

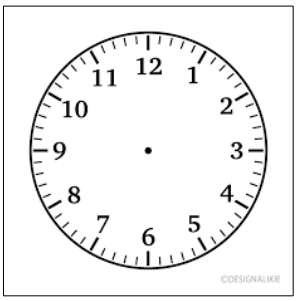

9 hour 12 minutes