A

SAMAGRA SHIKSHA KERALA

E-505

Second Term Evaluation 2024-2025

Social Science

Std: 5 **Time: 2 Hrs**

Instructions

1. 15 minutes cool-off time is to be allotted for reading and understanding the activities.
2. Answer any **FIVE** activities from the given **SEVEN** activities.
3. Try to answer all sub questions of the selected activities.

Activity 1

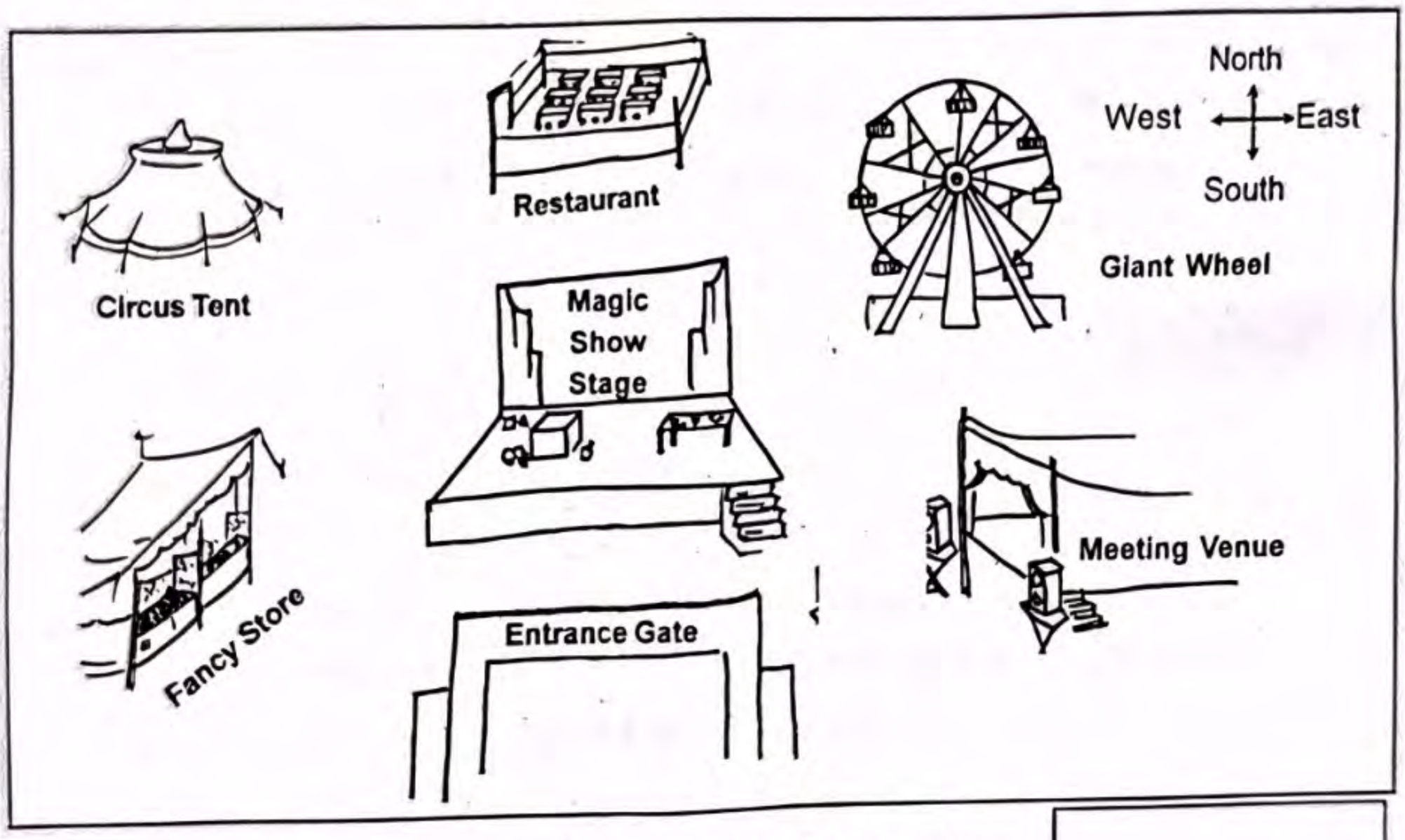

Observe the outline of the Exhibition ground.

A) Which direction of the Magic show stage is the restaurant?

B) Which direction should one move from the Giant Wheel to reach the Meeting Venue?

C) Which direction of the restaurant is the Entrance Gate?

D) Which direction should one move from the Giant Wheel to reach the Circus Tent?

E) Which direction should one move from the Fancy Store to reach the meeting venue?

Activity 2

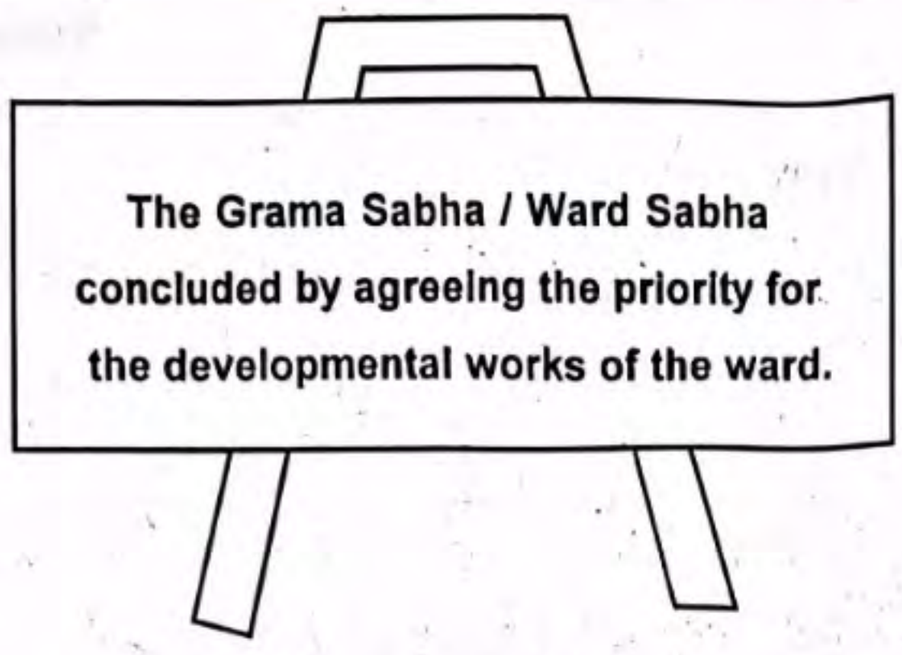

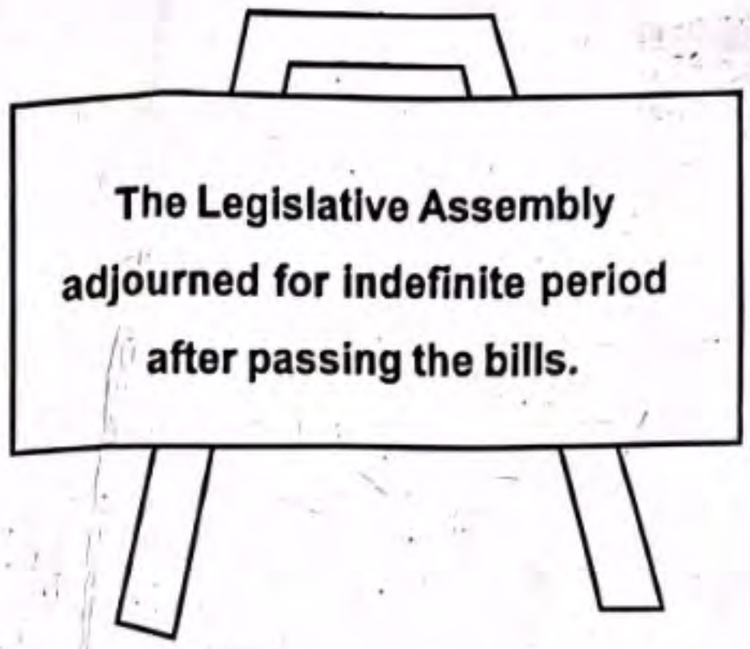

News related to the form of government existing in our country have been given.

A) Identify the Sabha which is associated with direct democracy?

B) January 25 is 'Voters Day'. As part of this, Mittu prepared a speech on the topic "Features of Democracy". One point is given below. Add more ideas.

- In democracy, the supreme power belongs to the people.
-
-
-
-

Activity 3

Under the leadership of Gandhiji, Indian people turned the freedom struggle into a mass movement using dress and clothing as a weapon of struggle.

A) Prepare a short note on the agitations related to dress led by Gandhiji.

B) Which ruler issued a proclamation in Travancore in 1859 granting the right to wear the upper clothes?

Activity 4

A) As part of the learning activity, Mia is preparing a Wall Magazine using the stickers in the shape of continents. Can you help Mia to identify the continents?

Shape of Continents	Name of Continents
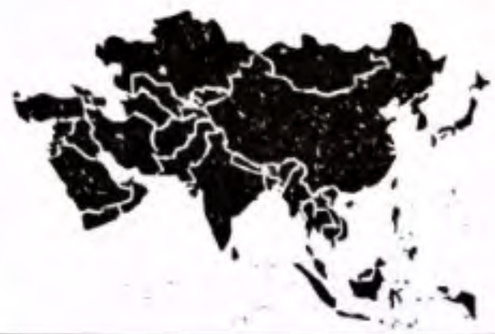	Asia
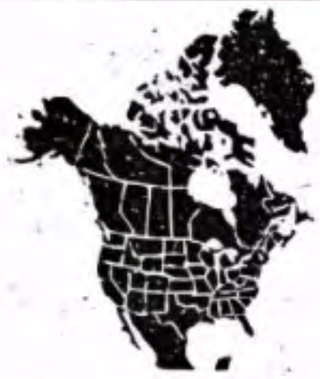	a) .....
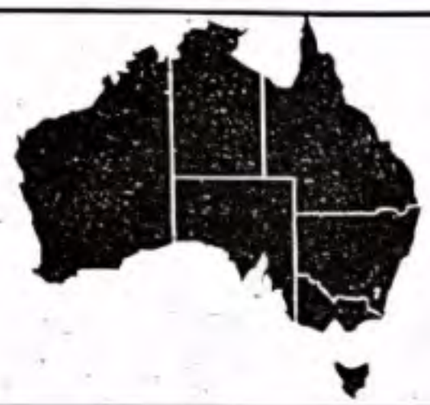	b) .....
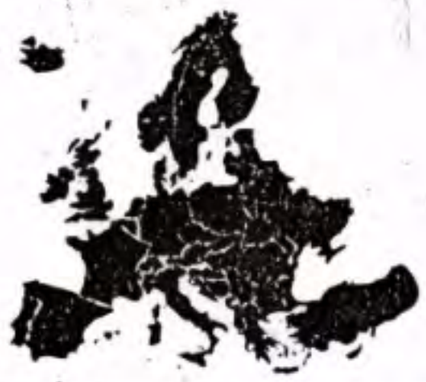	c) .....
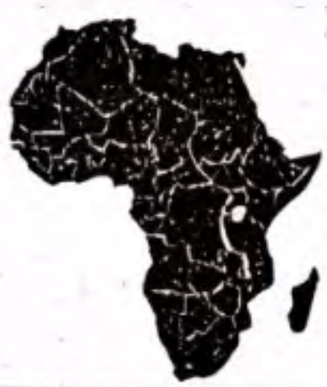	d) .....
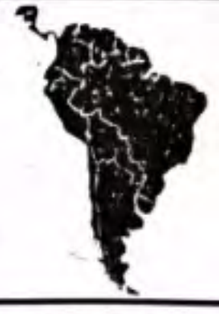	e) .....
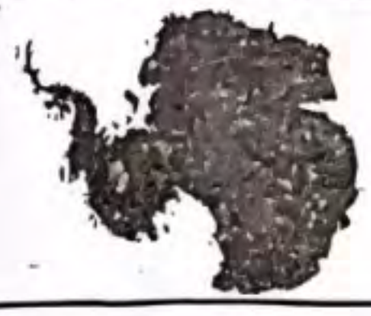	Antartica

Activity 5

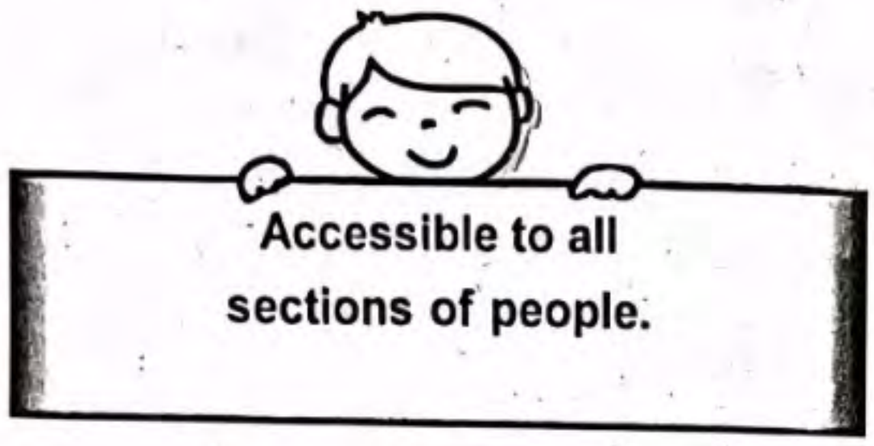

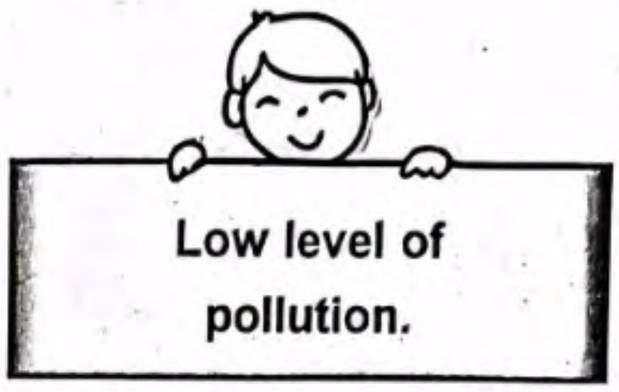

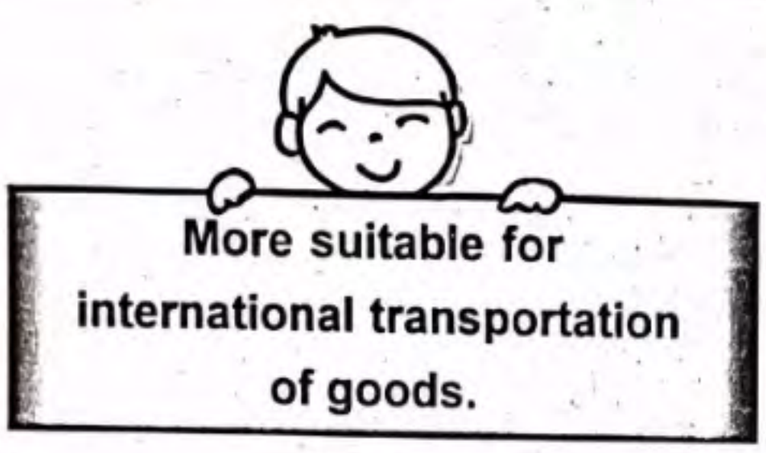

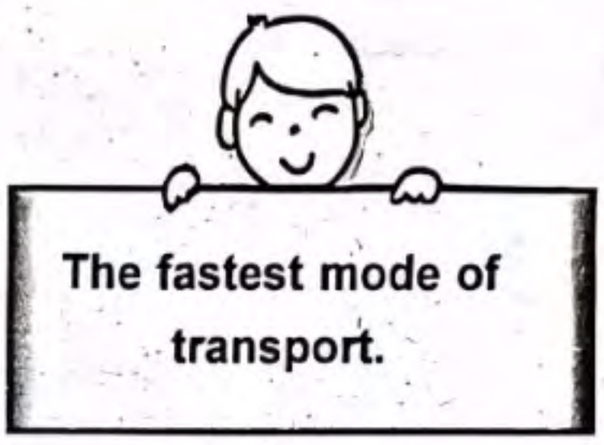

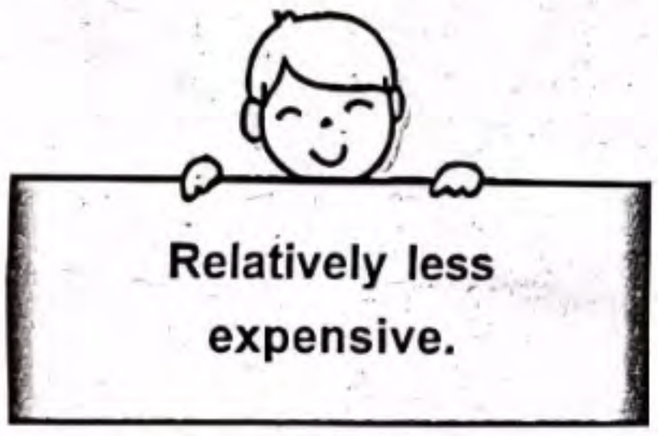

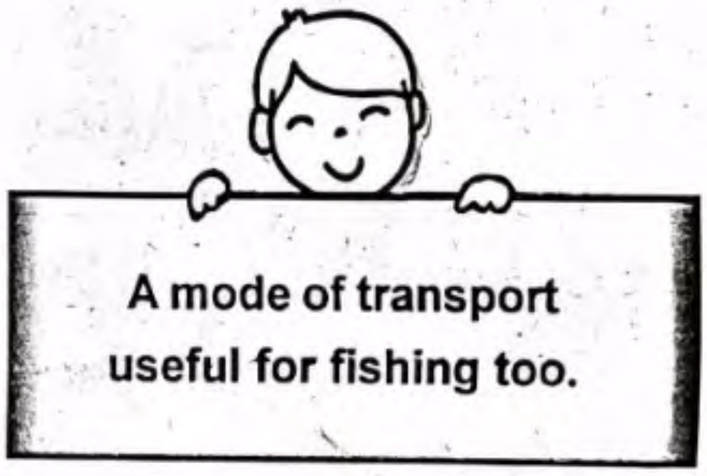

Transport system plays an important role in shaping the modern society.

A) Find and write the concepts related to water transport from the given statements.

Water Transport

-
-
-
-

B) Which city is known as the 'Venice of the East'?

a) Alappuzha b) Kochi

c) Kollam d) Kozhikode

Activity 6

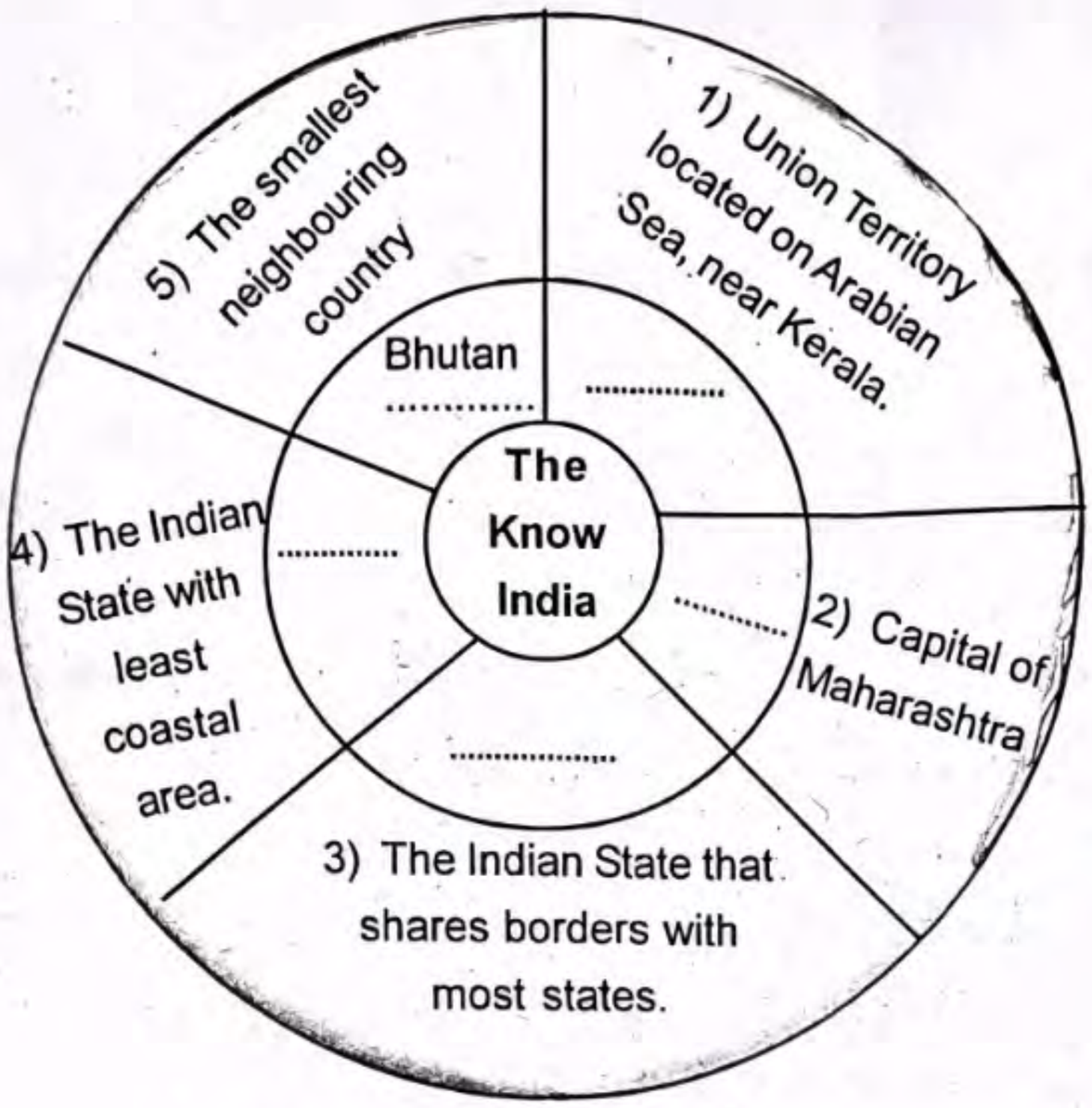

Tinu has prepared a concept map based on the theme 'Knowing India'.

A) Observe the map given below and complete the missing part.

1) .....

2) .....

3) .....

4) .....

5) Bhutan

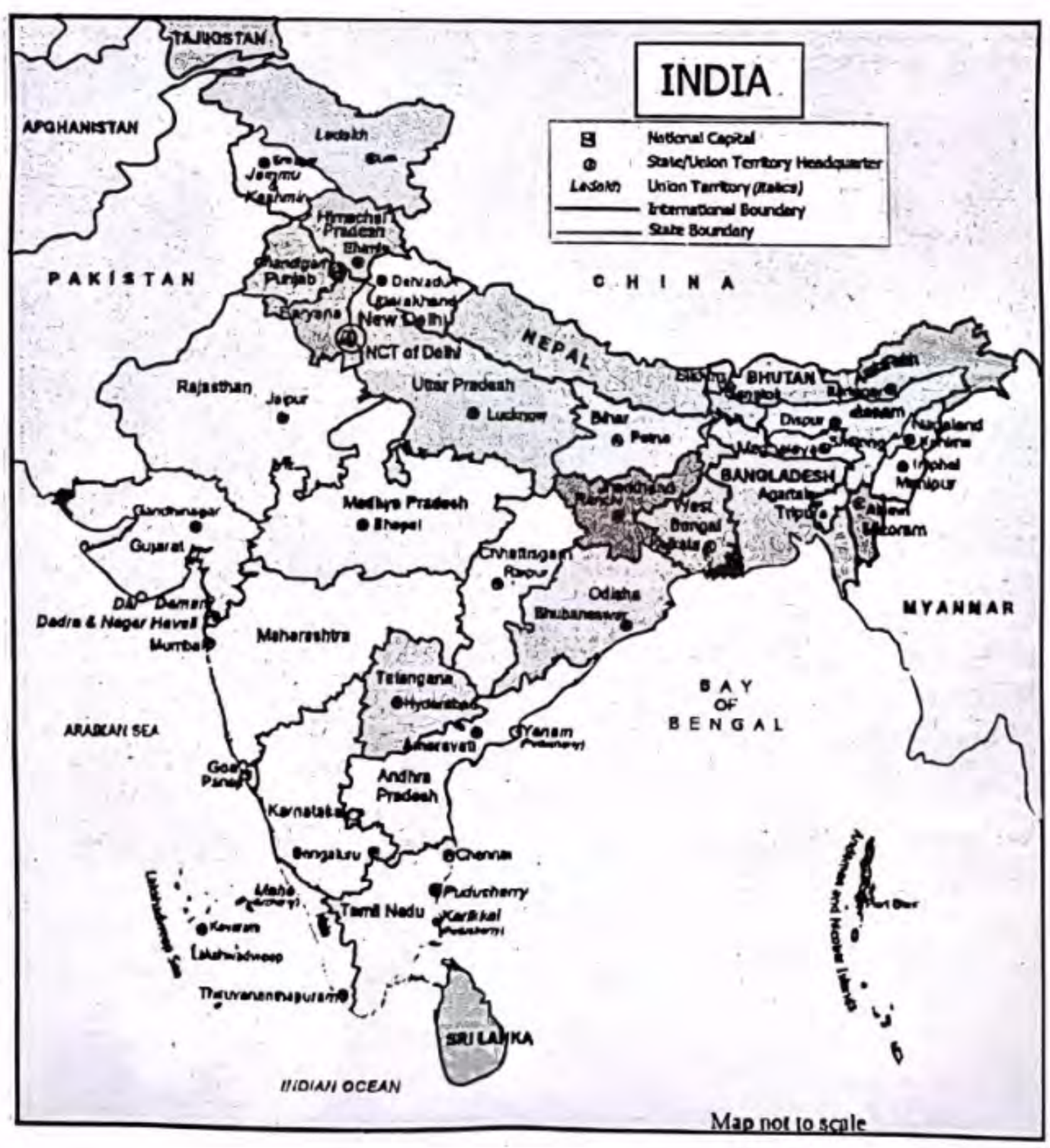

B) Identify the State

Located on the east coast of India.

Kolkata is the capital.

It shares borders with Bhutan, Nepal and Bangladesh.

Activity 7

Advancements in Science and Technology have paved the way for giant leaps in communication.

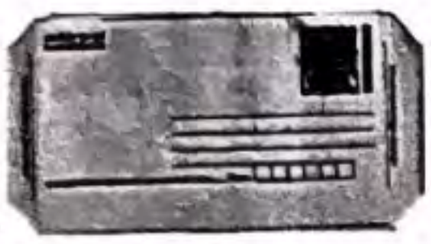

Inland

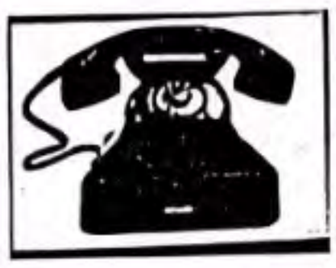

Telephone

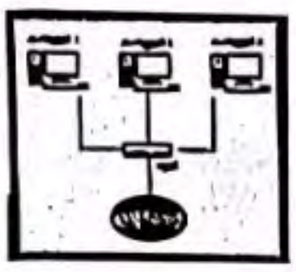

Internet

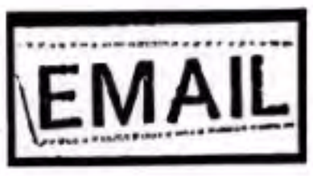

E-mail

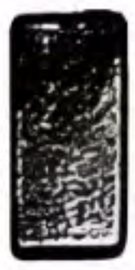

Mobile Phone

A) Compare and contrast Individual Communication methods with Mass Communication methods and make a note with examples.

B) Find and write the logo of India post from the given logos.

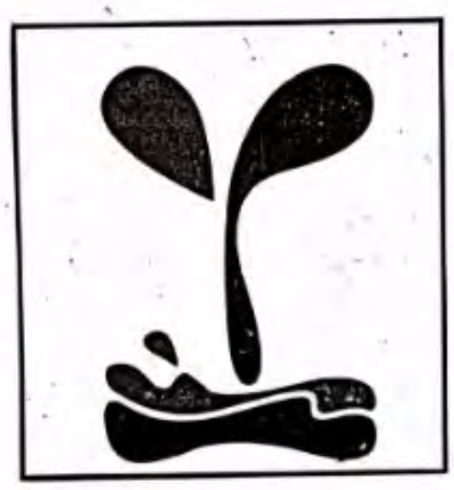

a)

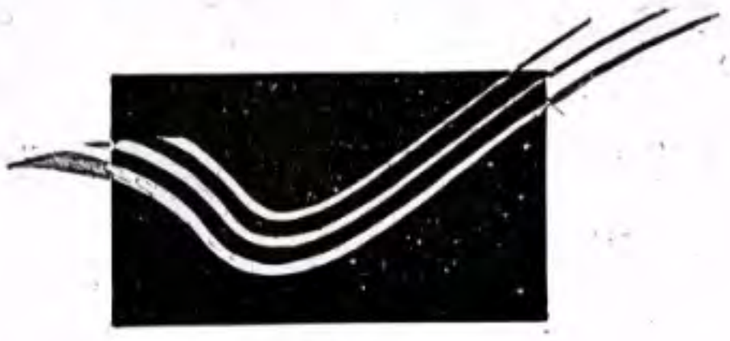

b)

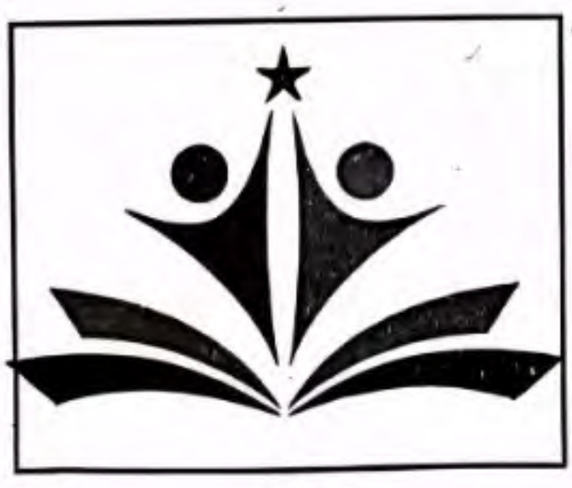

c)

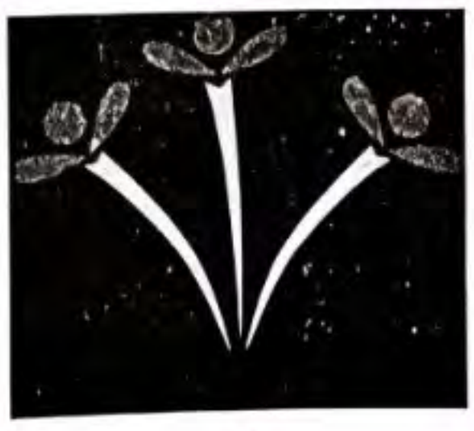

d)